Chapter 5: Diodes

This week we will explore another new passive circuit element, the diode. We will also explore some diode applications including conversion of an AC signal into a signal that never changes polarity. To go beyond this and make a real DC signal will take a few more tools including low-pass filters.

I. Theory

Nonlinear Devices

The diode is our first nonlinear circuit element. A nonlinear element passes a current that is not proportional to the voltage across it (i.e. it does not obey Ohm's Law). Note, though, that a small change in the voltage across a diode will still generate a small change in its current. That is, if the change in voltage is small enough that the change in current will be proportional to that small voltage change. Thus, even circuits with diodes can use a Thevenin model for small deviations from the quiescent (or normal) condition of the circuit.

Diodes

Diodes are an important component of a DC power supply since they can convert an alternating current to a direct current. Most of the time, we will model a diode as simply a one-way gate for current.

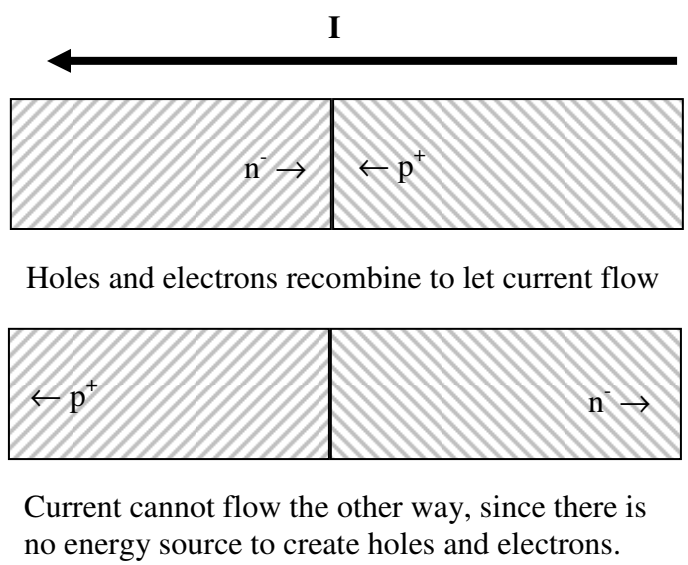

Figure 5.1: Hand-waving description of how a diode works in forward bias (top) and reverse bias modes (bottom).

In most wires and resistors, current is carried exclusively by electrons, which have negative charge. Semiconductors (silicon based devices) can use either negative charge carriers (electrons) or positively charged carriers (called holes) depending on what impurities have been added to the silicon when it was grown into a crystal. One type of impurity (called *n* doping) creates the negative carriers, and the other type of impurity (called *p* doping) creates positive carriers. A junction between p-doped and n-doped silicon makes a diode, as shown in figure 5.1, above. Electrons and holes can easily recombine with each other at a *pn* junction producing a net current flow

from *p* to *n*. However, if the current wants to flow in the other direction, so that both electrons and holes move away from the junction, then the junction will act like an open switch. Thus, diodes are simple devices with the remarkable property that they only conduct current in one direction.

Diode Model 1: The current gate

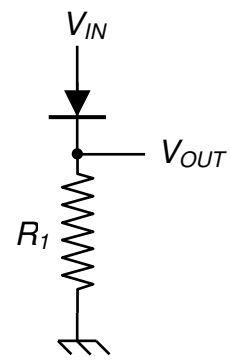

Figure 5.2: Diode as a one-way current gate

Diode Model 2: The Ebers-Moll model

For almost all practical purposes, we will treat a diode as a one-way current gate that also produces a 0.6 V voltage drop for silicon and 0.2 V drop for germanium. The voltage drop is due to the energy converted to heat as the electron-hole pair recombines. Diodes have a marking on them (sometimes just the line at the output end), showing the direction they conduct. In the accompanying figure, the diode will only conduct if $V_{IN} >$ 0.6 V. When the diode does conduct, any excess voltage drop shows up across the resistor. In other words, the diode just conducts enough current to set *I* such that

$$IR = V_{IN} - 0.6 \text{ V} \qquad (5.1)$$

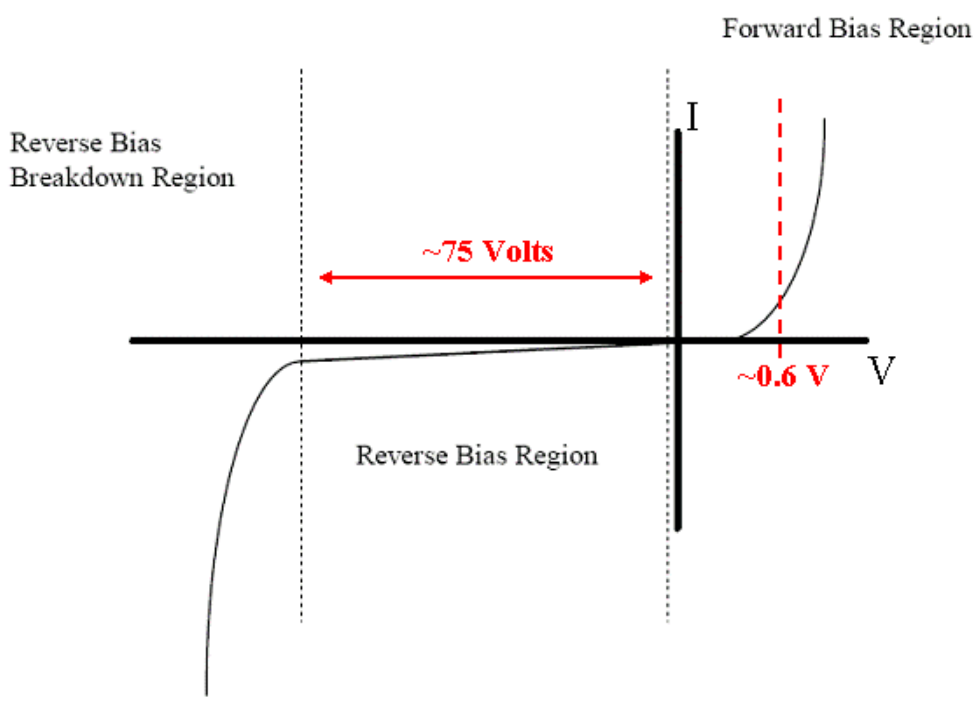

Figure 5.3: Typical silicon diode I-V characteristic curve

A more complete model of a diode would treat the resistance of the diode as a logarithm of the voltage applied. In this more complete model, shown graphically in figure 5.3 below, we note that the 0.6V threshold is only an approximation for reasonable voltages.

[figure adapted from etidweb.tamu.edu]

The I-V characteristic of a diode is given by the Ebers-Moll equation of solid state physics:

$$I = I_0[e^{V/(\eta V_T)} - 1] \tag{5.2}$$

Where for room temperature silicon, $I_0 = 10^{-9}A$, $\eta=2$, and $V_T=25.3\ mV$. This equation is valid in both the forward bias and the reverse bias regions, but does not apply in the breakdown region. Real diodes generally exhibit small deviations from this model.

II. Some Applications

Diodes have many applications. Here are a few of them:

A. Diode Rectifiers

Half-wave rectifier

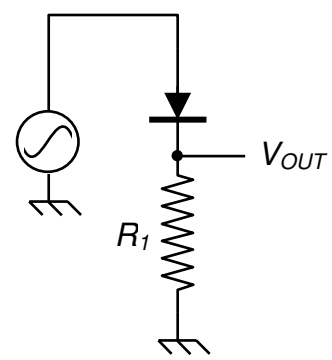

Figure 5.4: A half-wave rectifier

One of the most common uses for diode is to rectify AC voltage to make a DC power supply. Since a single diode can only conduct current one way, when the input wave goes negative, there will be no current, as in the half-wave rectifier circuit of figure 5.4, on the right.

Full-wave rectifier

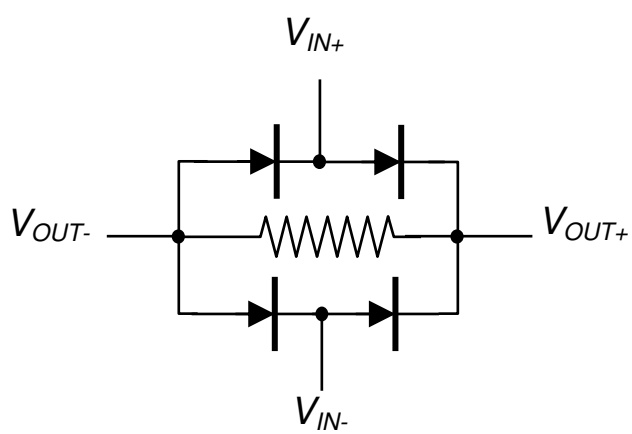

Figure 5.5: A full-wave rectifier circuit.

With four diodes, you can make both halves of the waves positive. This is called a full-wave rectifier diode bridge and is shown in figure 5.5 on the right. For both positive and negative swings of the input there is a forward path through the diode bridge. While two of the diodes are forward biased, the other two are reverse biased and effectively eliminated from the circuit. Both conduction paths cause current to flow in the same direction through the load resistor, accomplishing full-wave rectification.

Full-wave recitifiers are used in power supplies to convert AC voltages to DC voltages (or at least ones which are positive). A large capacitor in parallel with the output load resistor reduces the ripple from the rectification process.

B. Frequency multipliers

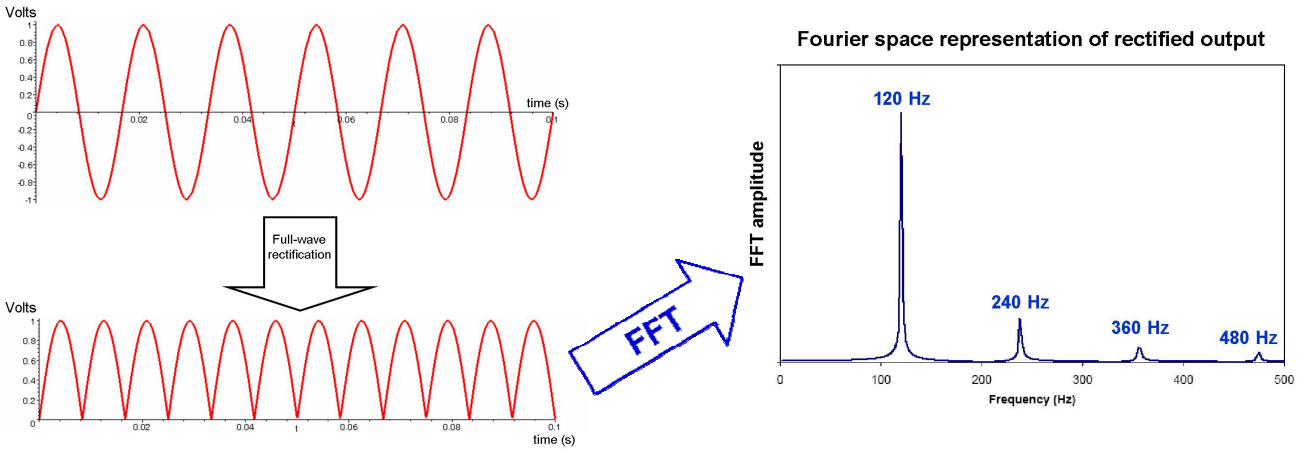

Figure 5.6: Ideal performance of a full-wave rectifier in the time and frequency domains.

A full-wave rectifier is also a frequency multiplier. The output of a rectified 60 Hz signal is at 120 Hz, but also has components at 240 Hz, 360 Hz, etc … as is shown in the figure below

In the above Fourier space representation, we have not included the zero frequency component (i.e. the DC bias) in the plot.

Filtering after the fullwave rectifier is used to remove the unwanted harmonics.

C. Frequency Mixers

A full-wave rectifier can also be used as a frequency mixer when two frequencies, $\mathbf{f_1}$ and $\mathbf{f_2}$ are input simultaneously into the full-wave rectifier: the output will include frequencies at $|\mathbf{f_1}-\mathbf{f_2}|$ and $\mathbf{f_1}+\mathbf{f_2}$, in addition to the harmonics of $\mathbf{2f_1}$ and $\mathbf{2f_2}$.

Design Exercises:

Design Exercise 5-1: Design a 12 V DC power supply out of a standard US AC line source (120 V AC, 60 Hz). Do quoted above 120 V AC refer to amplitude, RMS, or peak to peak voltage? Use some diodes, a transformer and a low pass filter (i.e. a large capacitor). You need to calculate the desired transformer coils ratio (do not forget about a diode voltage drop). The ripple voltage at the output of your supply should not exceed .1V when it has a 1 kOhm load.

Lab 5: Diodes

(estimated time: 30 minutes… 1 hour)
1. Measure the I-V characteristic of a diode (you may use a regular diode or an LED). Please make sure that you do not exceed ~100 mA though the diode. A good way to measure the I-V curve is to use the "one-way current gate" circuit from the course notes so that the resistor (100 Ohm recommended) limits the current flowing through the circuit. Also, try to keep your circuit components close to room temperature since there performance will change if they heat up. Do not use multimiters for current measurements.

(estimated time: 30 minutes)
2. Construct the full-wave rectifier with a voltage signal at 1 kHz, 4 diodes, an audio transformer, and a load resistor of 100 kΩ. Use a signal generator with 2 V peak to peak output and connect it to transformer in step up fashion. Measure the amplitude of the signal after transformer and characterize the output signal through the load resistor. Sketch the voltage across load resistor and measure the ripples value. For two different filtering capacitors (6.8 μF and 10 nF) connected in parallel to the load, sketch or save traces of the scope at the output and measure the ripples.

By the way, why do we need the transformer?

(estimated time: 30 minutes)
3. (Same set-up as question 2 but remove filtering capacitor) Use the FFT (Fast Fourier Transform) function to measure the frequency spectrum of the output. Measure the amplitude and frequency of the principal harmonics (i.e. the one you can see). How do you convert dB to Volts? What FFT window did you use? Does it matter?